SMART CHALLENGERS QUESTIONS – APRIL 2020

1. A monkey ascends a greased pole 21 meters high. In the first minute he ascends 5 meters and in the next minute descends 3 meters. If he continues this process, in how many minutes will he reach the top?

A.17

B.18

C.25

D.28

E.30

Ans-

2. Which number should replace the question mark "?"

17	8	5	5
13	7	5	4
6	12	6	3
10	6	4	?

A .4
B. 5
C. 6
D. 7

Ans

3.Bill Mason walks into an antique store and steals 1000$ bill from the store. 30 Minutes later, Mason returns back to the antique store and buy an antique watch priced at $700. Mason pay with the bill he has stolen and the owner returns him $300.

How much money did the owner lose?

A.1700
B.1000
C.1300
D.300

ANS:

4.

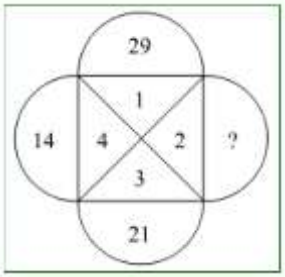

Which number replaces the question mark in the picture below ?

A.24
B.25
C.28
D.26

Ans-

5.What 5-digit number has the following features: If we place an extra numeral 1 at the beginning, we get a number three times smaller than if we put that numeral 1 at the end of the number.

A	42800
B	42850
C	42857
D	43857

Ans:

6.

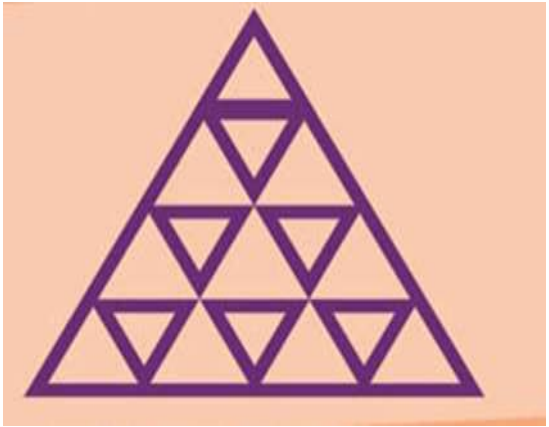

How many triangles are in this figure?

A	27
B	25
C	26
D	28

Ans:

7.

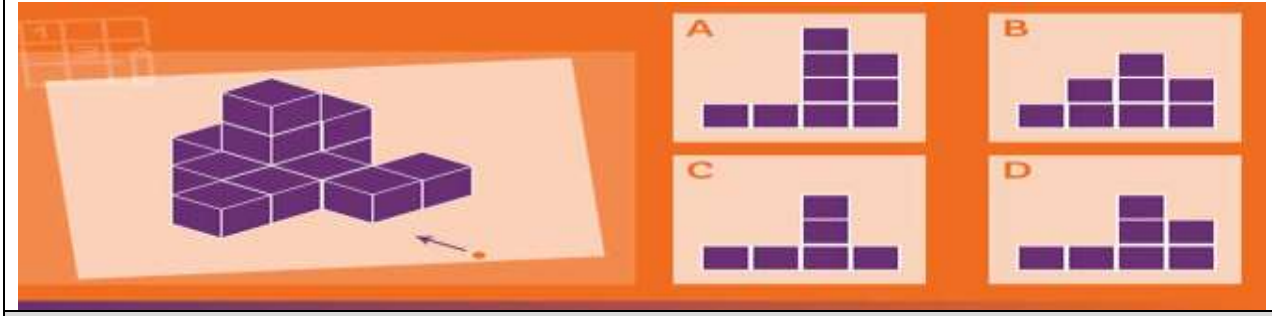

View the blocks on the left from the orange point and direction of the arrow. Which image on the right is the correct view?

Ans:

8. Which accurately describes the function of the chipset on a Motherboard?

A	The chipset is responsible for controlling data transfer to the hard disk only.
B	The chipset is responsible for controlling the transfer of data to and from computer peripherals.
C	The chipset is responsible for transferring data from the monitor to the CPU
D	The chipset allows the computer to select the operating system to use.
Ans:	
9 What happens for each extra day that goods are kept in ware house?	
A	Interest is lost on the capital invested on goods
B	More interest is gained on the capital invested on goods
C	More transport is needed for moving goods
D	Warehousing bill for the good is reduced
Ans:	
10. The Organelles of eukaryotic cells that are bounded by cell membrane are	
A	Mitochondria
B	Endoplasmic reticulum
C	Chloroplasts
D	All of above

11.

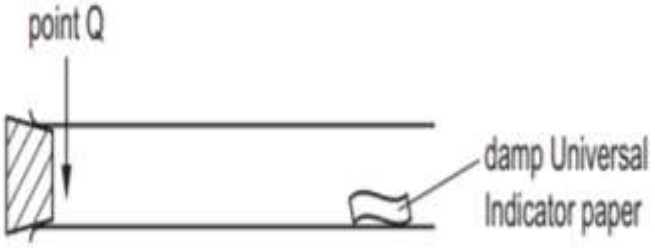

A gas is released at point Q in the Apparatus shown

Which gas changes the color of damp Universal Indicator paper more quicly?

	GAS	Relative molecular mass
A	Amonia	17
B	Carbon dioxide	44
C	Chlorine	71
D	Hydrogen	2
Ans:		

12.When a solid is melting , the temperature remains constant even though heat is being supplied because,

A	The heat is being used to break up the intermolecular bonds.
B	The solid is not absorbing any heat.
C	The molecules are moving faster.
D	The molecules are further apart.
Ans:	

13. Which of the following represents social cost of construction in the neighbourhood

A	Private costs + Private benefits
B	Private benefits + External benefits
C	Private costs + External cost
D	Private costs – Private benefits
Ans:	

14 . For the sentence below, find the correct coordinate adjectives that would best describe the noun.

The winters in the north can be very _____ and _____.	
A	Cold and Snowy
B	warm and freezing
C	Long and northern
D	Subtle and teachers
Ans	

15. Write the correct synonym to replace the underlined word. She was very <u>flippant</u> with her grandmother.

A	**Silly**
B	Angry
C	Disrespectful
D	Agreeable
Ans	

16. Which noun is an abstract noun?
hospital, hospitality, hospitable, inhospitable

A	Hospital
B	Hospitality
C	Hospitable
D	Inhospitable
Ans	

17. **Find the collective noun in the following sentence.**
The congregation greeted the bride and bridegroom.

A	Bride
B	Bridegroom
C	Congregation
D	Greeted
Ans	

18 Which one of the following sentences would be a good topic sentence (first sentence) for the paragraph below?

A	Burn injuries must be treated immediately.
B	Don't burn yourself on the iron.
C	Three men were burnt in a factory fire.
D	He has a burning passion for chocolate fingers.
Ans	

19. The creaking stairs made her jump in fear.

A Simple verb
B Participle
C Gerund
D Infinitive

Ans:

20. Her perfume had the best _____ I have ever smelled (same words spelled differently)

A cent
B sent
C scent
D since

Ans: