QUIZ QUESTIONS GRADE 3, 4 AND 5 (November 2019)

I) Choose the correct option

1)

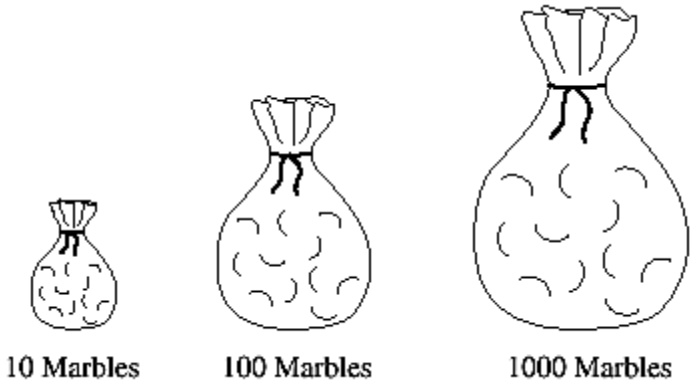

There is only one red marble in each of these bags.

Without looking in the bag, you are to pick a marble out of one of the bags. Which bag would give you the greatest chance of picking the red marble?

- **A) The bag with 10 marbles**
- **B) The bag with 100 marbles**
- **C) The bag with 1000 marbles**
- **D) All bags would give the same chance.**

2)

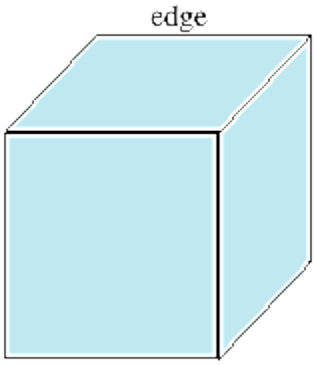

This picture shows a cube with one edge marked. How many edges does the cube have altogether?

- **A) 6**
- **B) 8**

C) 12

D) 24

3) Four children measured the width of a room by counting how many paces it took them to cross it. The chart shows their measurements.

Name	Number of Paces
Stephen	10
Erlane	8
Ana	9
Carlos	7

Who had the longest pace?

A) Stephen

B) Erlane

C) Ana

D) Carlos

4) Which of these would most likely be measured in milliliters?

A) The amount of liquid in a teaspoon

B) The weight (mass) of a pin

C) The amount of gasoline in a tank

D) The thickness of 10 sheets of paper

I **<u>Circle the related analogy.</u>**

1) **Hairdresser is to client as doctor is to patient / medicine / customer**
2) **Courage is to adventurer as fear is to bravery / explorer / coward**
3) **Land is to dirt as ocean is to rich / finger / water**
4) **Perplex is to confuse as irritate is to happy / annoy / mad**

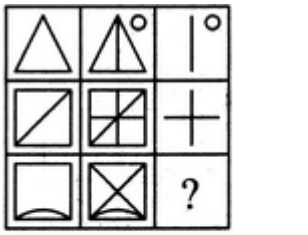

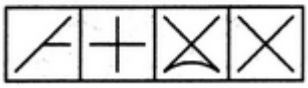

II Select a suitable figure from the four alternatives that would complete the figure matrix.

(1) (2) (3) (4)

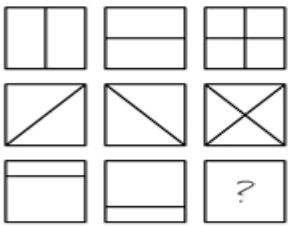

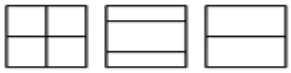

A B C

<u>III Numerical Ability</u>

a. 77, 75, 67, 65, ___, ___
b. 35, 33, 27, 25, ___, _____
c. 51, 49, 48, 46, ___, _____
d. ___, ___, 37, 29, 21, 13

Geography

I) Which are the neighboring counties of Pakistan?

II) Complete the following table.

Country	Capital city
A	
Afghanistan	
Albania	
Algeria	
Andorra	
Angola	
Antigua and Barbuda	
Argentina	
Armenia	
Australia	
Austria	
Azerbaijan	